QB365-Question Bank Software

SET-2

Series RLH

कोड नं. **32/2**
Code No.

रोल नं.
Roll No.

परीक्षार्थी कोड को उत्तर-पुस्तिका के मुख-पृष्ठ पर अवश्य लिखें ।

Candidates must write the Code on the title page of the answer-book.

- कृपया जाँच कर लें कि इस प्रश्न-पत्र में मुद्रित पृष्ठ **8 + 2** मानचित्र हैं ।
- प्रश्न-पत्र में दाहिने हाथ की ओर दिए गए कोड नम्बर को छात्र उत्तर-पुस्तिका के मुख-पृष्ठ पर लिखें ।
- कृपया जाँच कर लें कि इस प्रश्न-पत्र में **30** प्रश्न हैं ।
- **कृपया प्रश्न का उत्तर लिखना शुरू करने से पहले, प्रश्न का क्रमांक अवश्य लिखें ।**
- इस प्रश्न-पत्र को पढ़ने के लिए 15 मिनट का समय दिया गया है । प्रश्न-पत्र का वितरण पूर्वाह्न में 10.15 बजे किया जाएगा । 10.15 बजे से 10.30 बजे तक छात्र केवल प्रश्न-पत्र को पढ़ेंगे और इस अवधि के दौरान वे उत्तर-पुस्तिका पर कोई उत्तर नहीं लिखेंगे ।
- Please check that this question paper contains **8** printed pages **+ 2** Maps.
- Code number given on the right hand side of the question paper should be written on the title page of the answer-book by the candidate.
- Please check that this question paper contains **30** questions.
- **Please write down the Serial Number of the question before attempting it.**
- 15 minute time has been allotted to read this question paper. The question paper will be distributed at 10.15 a.m. From 10.15 a.m. to 10.30 a.m., the students will read the question paper only and will not write any answer on the answer-book during this period.

संकलित परीक्षा – II

SUMMATIVE ASSESSMENT – II

सामाजिक विज्ञान

SOCIAL SCIENCE

निर्धारित समय : 3 घण्टे | *अधिकतम अंक : 90*

Time allowed : 3 hours | *Maximum Marks : 90*

QB365-Question Bank Software

सामान्य निर्देश :

(i) इस प्रश्न-पत्र में कुल **30** प्रश्न हैं । सभी प्रश्न **अनिवार्य** हैं ।

(ii) प्रत्येक प्रश्न के अंक उसके सामने दिए गए हैं ।

(iii) प्रश्न संख्या **1** से **8** तक अति लघु-उत्तरीय प्रश्न हैं । प्रत्येक प्रश्न **1** अंक का है ।

(iv) प्रश्न संख्या **9** से **20** तक प्रत्येक प्रश्न **3** अंक का है । इनमें से प्रत्येक प्रश्न का उत्तर **80** शब्दों से अधिक का नहीं होना चाहिए ।

(v) प्रश्न संख्या **21** से **28** तक प्रत्येक प्रश्न **5** अंक का है । इनमें से प्रत्येक प्रश्न का उत्तर **100** शब्दों से अधिक का नहीं होना चाहिए ।

(vi) प्रश्न संख्या **29** और **30** इतिहास और भूगोल के मानचित्र वाले प्रश्न प्रत्येक **3** अंक के हैं । इन्हें पूरा करने के बाद, मानचित्रों को उत्तर-पुस्तिका के अंदर नत्थी कर दीजिए ।

General Instructions :

(i) *The question paper has **30** questions in all. All questions are **compulsory**.*

(ii) *Marks are indicated against each question.*

(iii) *Questions from serial number **1** to **8** are Very Short Answer Questions. Each question carries **1** mark.*

(iv) *Questions from serial number **9** to **20** are **3** marks questions. Answers of these questions should not exceed **80** words each.*

(v) *Questions from serial number **21** to **28** are **5** marks questions. Answers of these questions should not exceed **100** words each.*

(vi) *Question number **29** and **30** are map questions of **3** marks each from History and Geography both. After completion, attach the maps inside your answer-book..*

QB365-Question Bank Software

1. मान लीजिए कि आपके माता-पिता आपके साथ सोने के आभूषण खरीदना चाहते हैं; तो इसके लिए आप आभूषणों पर कौन-सा शब्दचिह्न (लोगो) देखना चाहोगे ? *1*

Suppose your parents want to purchase Gold jewellery along with you; then which logo will you look for on the jewellery ?

2. 'राष्ट्रीय विनिर्माण प्रतिस्पर्धा परिषद्' की स्थापना क्यों की गई है ? *1*

Why has the 'National Manufacturing Competitiveness Council' been set up ?

3. भारतीय जनता पार्टी का मुख्य प्रेरक सिद्धान्त क्या है ? *1*

What is the guiding philosophy of Bharatiya Janata Party ?

4. विनिमय की प्रक्रिया में मुद्रा किस प्रकार माध्यम का काम करती है ? *1*

How does money act as a medium of exchange ?

5. आप यह कैसे कह सकते हैं कि लोकतांत्रिक व्यवस्थाएँ राजनीतिक समानता पर आधारित होती हैं ? *1*

How can you say that democracies are based on political equality ?

6. व्यापार अवरोधक से क्या अभिप्राय है ? *1*

What is meant by trade barrier ?

7. राजनीतिक दलों में पक्षपात क्यों विकसित होता है ? *1*

Why do political parties involve partisanship ?

8. फ्रान्सीसी क्रान्तिकारियों का मुख्य उद्देश्य क्या था ?

अथवा

यातना शिविरों का क्या अर्थ है ? *1*

What was the main aim of the French revolutionaries ?

OR

What is the meaning of concentration camps ?

QB365-Question Bank Software

QB365-Question Bank Software

9. उदाहरण देकर स्पष्ट कीजिए कि क्षतिपूर्ति निवारण के अधिकार का आप किस प्रकार उपयोग कर सकते हैं । *3*

Explain with an example how you can use the right to seek redressal.

10. देहात में असहयोग आन्दोलन के फैलने का वर्णन कीजिए । *3*

Describe the spread of Non-Cooperation Movement in the countryside.

11. "विदेशी व्यापार विभिन्न देशों के बाज़ारों को आपस में जोड़ता है ।" कथन के पक्ष में तर्क दीजिए । *3*

"Foreign trade integrates the markets in different countries." Support the statement with arguments.

12. भारत में जलमार्गों की किन्हीं तीन विशेषताओं का वर्णन कीजिए । *3*

Describe any three features of waterways in India.

13. आधुनिक मुद्रा को, जिसका अपना कोई उपयोग नहीं है, विनिमय का माध्यम क्यों स्वीकार किया जाता है ? कारण ज्ञात कीजिए । *3*

Why is modern currency accepted as a medium of exchange without any use of its own ? Find out the reason.

14. "चुनौती प्रगति के लिए एक सुअवसर है ।" इस कथन के पक्ष में अपने तर्क दीजिए । *3*

"A challenge is an opportunity for progress." Support the statement with your arguments.

15. धन बल और बाहु बल किस प्रकार चुनावों में महत्त्वपूर्ण भूमिका निभाते हैं ? स्पष्ट कीजिए । *3*

How do money and muscle power play an important role in elections ? Explain.

16. यूरोप में संस्कृति के माध्यम से राष्ट्रवाद किस प्रकार विकसित हुआ ? स्पष्ट कीजिए ।

अथवा

पॉल बर्नार्ड ने वियतनाम के आर्थिक विकास के पक्ष में किस प्रकार के तर्क प्रस्तुत किए ? स्पष्ट कीजिए । *3*

How did nationalism develop through culture in Europe ? Explain.

OR

How did Paul Bernard argue in favour of economic development of Vietnam ? Explain.

QB365-Question Bank Software

QB365-Question Bank Software

17. उपनिवेशवाद के विरुद्ध 'नमक यात्रा' किस प्रकार एक प्रभावी हथियार बनी ? स्पष्ट कीजिए । *3*

How did 'Salt March' become an effective tool of resistance against colonialism ? Explain.

18. 'छोटानागपुर पठारी क्षेत्र' में लोहा और इस्पात के अधिकांश उद्योग संकेंद्रित क्यों हैं ? कारणों का विश्लेषण कीजिए । *3×1=3*

Why has the 'Chhotanagpur Plateau Region' the maximum concentration of iron and steel industries ? Analyse the reasons.

19. भारत में ऊर्जा की समस्या को सौर ऊर्जा कैसे कुछ हद तक हल कर सकती है ? अपने विचार लिखिए । *3*

How can solar energy solve the energy problem to some extent in India ? Give your opinion.

20. लोकतान्त्रिक व्यवस्था किस प्रकार नागरिकों की आवश्यकताओं और अपेक्षाओं के प्रति उत्तरदायी और ज़िम्मेवार है ? विश्लेषण कीजिए । *3*

How is democracy accountable and responsive to the needs and expectations of the citizens ? Analyse.

21. "वैश्वीकरण और उत्पादकों के बीच बृहत्तर प्रतिस्पर्धा से उपभोक्ताओं को लाभ हुआ है ।" उदाहरणों सहित इस कथन की पुष्टि कीजिए । *5×1=5*

"Globalisation and greater competition among producers has been advantageous to consumers." Support the statement with examples.

22. भारत में प्रथम विश्व युद्ध द्वारा थोपी गई किन्हीं पाँच प्रमुख समस्याओं को स्पष्ट कीजिए । *5×1=5*

Explain any five major problems posed by the First World War in India.

23. आरंभिक वर्षों में सूती वस्त्र उद्योग कपास उत्पादन क्षेत्रों तक ही क्यों संकेन्द्रित था ? स्पष्ट कीजिए । *5*

Why was the cotton textile industry concentrated in the cotton growing belt in the early years ? Explain.

QB365-Question Bank Software

QB365-Question Bank Software

24. भारत की अर्थव्यवस्था में बैंक किस प्रकार महत्त्वपूर्ण भूमिका निभाते हैं ? स्पष्ट कीजिए । *5*

How do banks play an important role in the economy of India ? Explain.

25. भारत में सबसे प्रचुर मात्रा में पाया जाने वाला जीवाश्म ईंधन कौन-सा है ? इसके विभिन्न रूपों के महत्त्व का आकलन कीजिए । *1+4=5*

Which is the most abundantly available fossil fuel in India ? Assess the importance of its different forms.

26. "दुनियाभर में लोकतंत्र का विकास जन संघर्षों और आंदोलनों से हुआ है ।" इस कथन की उदाहरणों सहित पुष्टि कीजिए । *5*

"The democracy has been evolved through struggles and movements all over the world." Support the statement with examples.

27. राजनीतिक दल का क्या अभिप्राय है ? राजनीतिक दल के तीन अवयवों का वर्णन कीजिए । *2+3=5*

What is meant by a political party ? Describe the three components of a political party.

28. फ्रान्सीसी क्रान्तिकारियों द्वारा उठाए गए किन्हीं पाँच कदमों का वर्णन कीजिए, जिससे फ्रान्सीसी लोगों में एक सामूहिक पहचान की भावना पैदा हो सकी ।

अथवा

'मेकोंग डेल्टा क्षेत्र' के विकास के लिए फ्रान्सीसियों द्वारा उठाए गए किन्हीं पाँच कदमों का वर्णन कीजिए । *5*

Describe any five steps taken by the French Revolutionaries to create a sense of collective identity among the French people.

OR

Describe any five steps taken by the French for the development of the 'Mekong Delta Region'.

QB365-Question Bank Software

QB365-Question Bank Software

29. तीन लक्षण A, B और C, **भारत** के दिए गए राजनीतिक रेखा-मानचित्र (पृष्ठ 9 पर), में अंकित किए गए हैं । इन लक्षणों को निम्नलिखित जानकारी की सहायता से पहचानिए और उनके सही नाम, मानचित्र पर खींची गई रेखाओं पर लिखिए : *3×1=3*

A. वह स्थान जहाँ भारतीय राष्ट्रीय कांग्रेस का अधिवेशन हुआ था ।

B. वह स्थान जो किसानों के सत्याग्रह से जुड़ा था ।

C. वह स्थान जो असहयोग आन्दोलन को वापस लेने से जुड़ा था ।

Three features A, B and C are marked on the given political outline map of **India** (on page 9). Identify these features with the help of the following information and write their correct names on the lines marked in the map :

A. The place where the Indian National Congress Session was held.

B. The place associated with the Peasant's Satyagraha.

C. The place related to calling off the Non-Cooperation Movement.

नोट : *निम्नलिखित प्रश्न केवल **दृष्टिबाधित परीक्षार्थियों** के लिए प्रश्न संख्या 29 के स्थान पर हैं :*

Note : *The following questions are for the **Visually Impaired Candidates** only, in lieu of Q. No. 29 :*

(29.1) उस स्थान का नाम लिखिए, जहाँ भारतीय राष्ट्रीय कांग्रेस का अधिवेशन दिसम्बर 1920 में हुआ था ।

(29.2) उस स्थान का नाम लिखिए, जो नील की खेती करने वाले किसानों के आन्दोलन से जुड़ा था ।

(29.3) उस स्थान का नाम लिखिए, जो गुजरात में किसानों के सत्याग्रह से जुड़ा था । *3×1=3*

(29.1) Name the place where the Indian National Congress Session was held in December 1920.

(29.2) Name the place associated with the movement of Indigo Planters.

(29.3) Name the place related to the Satyagraha of peasants in Gujarat.

QB365-Question Bank Software

QB365-Question Bank Software

30. (30.1) दो लक्षण A और B, **भारत** के दिए गए राजनीतिक रेखा-मानचित्र (पृष्ठ 11 पर), में अंकित किए गए हैं । इन लक्षणों को निम्नलिखित जानकारी की सहायता से पहचानिए और उनके सही नाम, मानचित्र पर खींची गई रेखाओं पर लिखिए : *2×1=2*

A. लौह-अयस्क खानें

B. पूर्व-पश्चिम गलियारे का सिरे का स्टेशन

(30.2) निम्नलिखित को भारत के इसी राजनीतिक रेखा-मानचित्र पर दर्शाइए और उसका नाम लिखिए : *1*

विशाखापट्नम — सॉफ्टवेयर प्रौद्योगिकी पार्क

(30.1) Two features A and B are marked on the given political outline map of **India** (on page 11). Identify these features with the help of the following information and write their correct names on the lines marked in the map :

A. Iron-ore mines

B. Terminal Station of East-West Corridor

(30.2) On the same political outline map of India, locate and label the following :

Vishakhapatnam — Software Technology Park

नोट : *निम्नलिखित प्रश्न केवल **दृष्टिबाधित परीक्षार्थियों** के लिए प्रश्न संख्या 30 के स्थान पर हैं :*

Note : *The following questions are for the **Visually Impaired Candidates** only, in lieu of Q. No. 30 :*

(30.1) बेलाडिला लौह-अयस्क खानें किस राज्य में स्थित हैं ?

(30.2) पूर्व-पश्चिम गलियारे के पश्चिमी सिरे के स्टेशन का नाम लिखिए ।

(30.3) कर्नाटक राज्य में स्थित प्रसिद्ध सॉफ्टवेयर प्रौद्योगिकी पार्क का नाम लिखिए । *3×1=3*

(30.1) In which state are Bailadila Iron-ore mines located ?

(30.2) Name the Western Terminal Station of East-West Corridor.

(30.3) Name the well-known Software Technology Park located in Karnataka State.

QB365-Question Bank Software

QB365-Question Bank Software

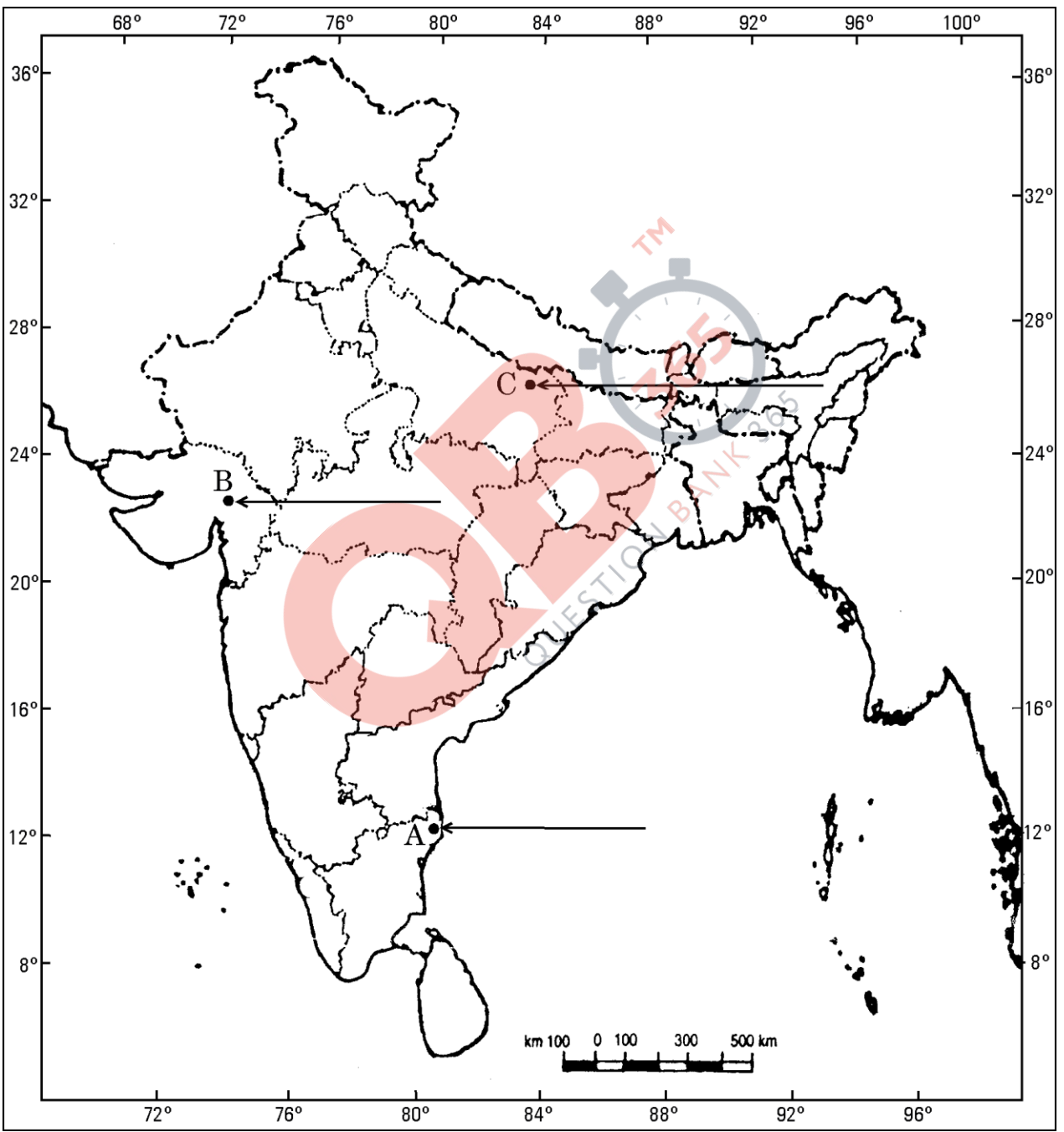

प्रश्न सं. 29 के लिए

For question no. 29

भारत का रेखा-मानचित्र (राजनीतिक)

Outline Map of India (Political)

QB365-Question Bank Software

QB365 TM QUESTION BANK 365

QB365-Question Bank Software

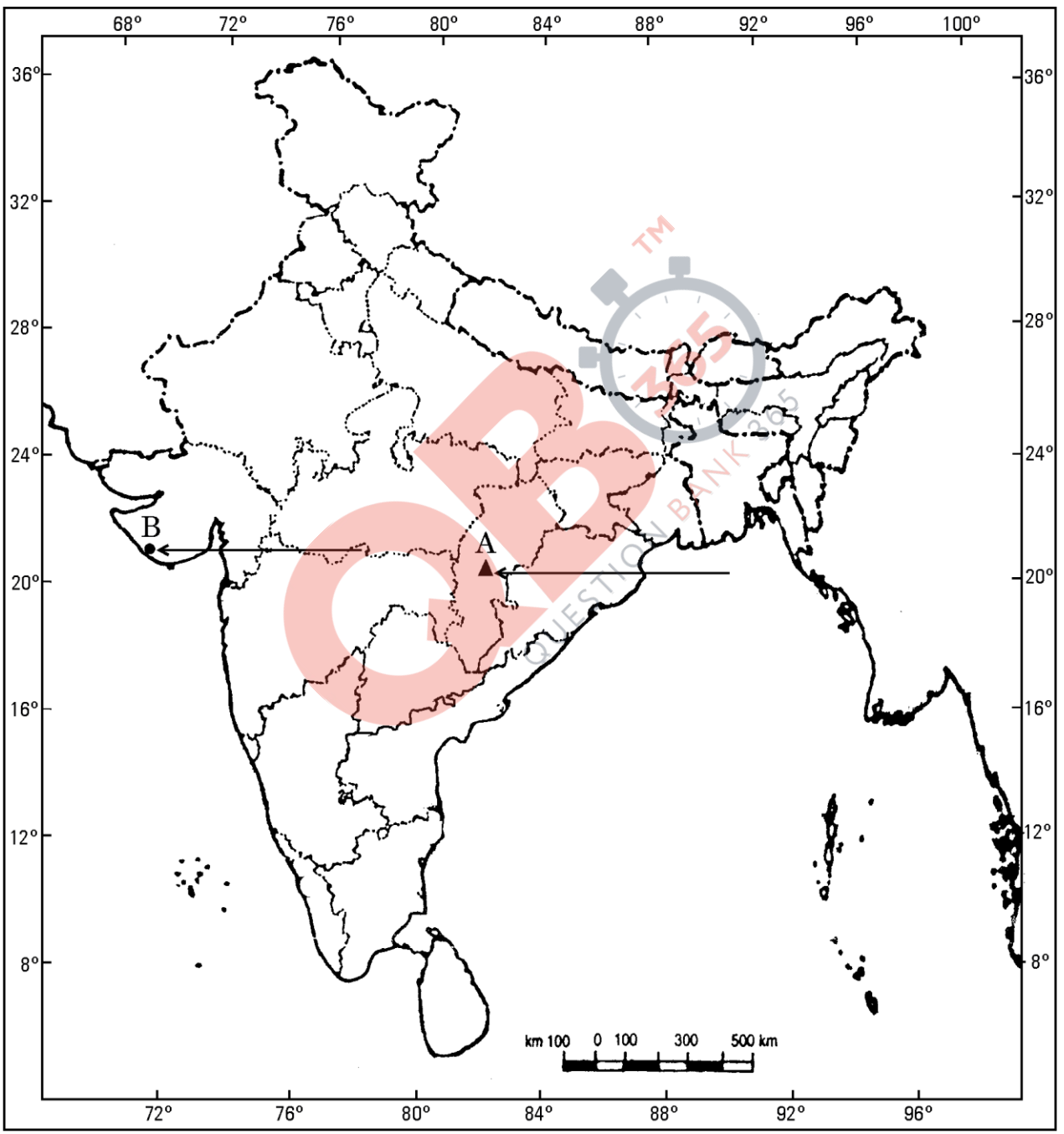

प्रश्न सं. 30 के लिए

For question no. 30

भारत का रेखा-मानचित्र (राजनीतिक)

Outline Map of India (Political)

QB365-Question Bank Software

MARKING SCHEME
SOCIAL SCIENCE (OUTSIDE DELHI)

SECONDARY SCHOOL EXAMINATION
SA-II EXAMINATION
MARCH 2015

CODE NO. 32/1,32/2,32/3

SET-2

Q.NO.	EXPECTED ANSWERS/ VALUE POINTS		MARKS
1	The logo for purchase of Gold jewellary is '**Hallmark**'.	Eco Pg:85	1
2	**National Manufacturing Competitiveness Council(NMCC) has been set up:** To improve the productivity, economists predict that manufacturing can achieve its target over the next decades.	Geog Pg:66	1
3	The guiding philosophy of Bharatiya Janta Party is: Cultural Nationalism / India's ancient culture and values	DP.Pg:80	1
4	**Money acts as a medium of exchange** as it acts as an intermediate in the exchange process and transactions. We can buy things if we have money in our pockets.	Eco Pg.40	1
5	**Democracies are based on political equality because :** All individuals have equal weight in electing representatives. (Right to vote)	History Pg:95	1
6	Tax on imports is known as Trade Barrier.	Eco.Pg:64	1
7	**Political parties involve partisanship because :** The parties are a part of the society and thus they involve partisanship.	DP Page:73	1

8	**The main aim of French revolutionaries was:** 1) To create a sense of collective identity amongst the French people. Or A prison where people are detained without due process of law.	History Pg.5 HistoryPg.40	1
9	**Right to seek Redressal** 1) Consumers have the right to seek redressal against unfair trade practices and exploitation. 2) If any damage is done to a consumer, he has the right to get compensation depending on the degree of damage. 3) There is a need to provide to an easy and effective public system by which this can be done. 4) Example of Prakash or any other relevant example to be explained. 5) Any other relevant point (Any two points & one example to be explained)	Eco. Pg:82	2+1=3
10	**Non-Cooperation Movement Spread in the countryside:-** In Awadh, peasants were led by Baba Ramchandra. Here the movement was against talukadars and landlords who demanded from peasant's exorbitantly high rents and a variety of other cesses. Peasants had to do begar and work at land lords forms without any payments. As tenants they had no security of tenure were regularly evicted so that they have no right over the leased land. The peasant movement demanded reduction of revenue, abolition of begar and social boycott of oppressive landlords. In the meantime Jawaharlal Nehru began going around the villages in Awadh. The Awadh Kisan Sabha was set up in the villages. The peasant movement, however, developed in forms that the Congress leadership was unhappy with. As the movement spread, the houses of talukdars and merchants were attacked: bazars were looted and grain hoards were taken over. (To be assessed as a whole)	History Pg.59	3x1=3

11	**"Foreign trade integrates the market in different countries" because** 1) Foreign trade creates an opportunity for the producers to reach beyond the domestic markets. 2) Producers can sell their produce not only in markets located within the country but also can compete in markets located in other countries of the world. 3) Similarly for the buyers import of goods produced in another country is one way of expanding the choice of goods beyond what is domestically produced. 4) Choice of goods in the markets rises. 5) Prices of similar goods in the two markets tend to become equal. 6) Producers in the two countries now closely compete against each other. 7) Any other relevant point. (Any three points to be explained)	Eco Pg:59,61	3x1=3
12	**Features of waterways in India are:** 1) India has been one of the seafaring countries. 2) Sea men sailed far and near; carrying and spreading Indian commerce and culture. 3) Waterways are the cheapest means of transport. 4) They are most suitable for carrying heavy and bulky goods over long distance. 5) It is fuel efficient, environment friendly mode of transport. 6) 95% of the country's trade volume is moved by sea. 7) Any other relevant point. (Any 3 points to be explained)	Geog Pg 87	3x1=3

13	**Modern currency is accepted as a medium of exchange without any use of its own because:** 1) Modern currency is authorized by the government of a country. 2) In India, the Reserve Bank of India issues all currency notes on behalf of central Government. 3) No other individual or organization is allowed to issue currency. 4) The law legalises the use of rupee as a medium of payment that cannot be refused in settling transactions in India. 5) No individual in India can legally refuse a payment made in Rupees. 6) Any other relevant point. (Any three points to be explained)	Eco.Pg:40	3x1=3
14	**A challenge is an opportunity for progress because:** 1) A challenge is not just a problem 2) A challenge is a difficulty that carries within it an opportunity for progress 3) Once we overcome a challenge we go up to a higher level than before 4) Legal challenges alone cannot overcome challenges to democracy like inequality, poverty, unemployment illiteracy, regionalism, casteism, communalism etc. 5) Legal constitutional changes and the cooperation of the citizen is the need of the hour. 6) Any other relevant point (Any three points to be analyzed)	DP Pg:102,108	3x1=3
15	**Money and Muscle power play an important role in elections because:** 1) Role of money and muscle power in parties especially during elections is growing. 2) Parties tend to nominate those candidates who have or can raise lots of money. 3) Rich people and companies who give funds to the parties tend to have		

	influence on the policies and decisions of the party. 4) In some cases parties support criminals who can win election. 5) Democrats all over the world are worried over the increasing role of rich people and big companies in democratic politics. 6) Any other relevant point. (Any three points to be explained)	DP Pg:84	3x1=3
16	**Nationalism developed through culture in Europe:** 1) Culture played an important role in creating the idea of the nation, art and poetry, stories and music helped to express and shape nationalist feelings. 2) Romanticism a cultural movement which sought to develop a particular form of nationalist sentiment. Romantic artists and poets generally criticized the glorification of reason and science and focussed instead on emotions, intuition and mystical feelings. 3) German philosopher Johann Gottfried Herder claimed that true German culture was to be discovered among the common people- das volk. It was through folk songs, folk poetry and folk dances that the true spirit of a nation was popularized. 4) The emphasis on vernacular language and the collection of local folklore was used to carry the modern nationalist message to large audiences who were mostly illiterates. 5) Any other relevant point. (Any three points to be explained) Or **Paul Bernard's arguments in favour of economic development of Vietnam:** 1) He argued that the purpose of acquiring colonies was to make profits. 2) Economy was developed and the standard of living of the people improved, they would buy more goods. 3) The market would consequently expand, leading to better profits for French business. 4) To reduce rural poverty and increase agricultural productivity it was necessary to carry out land reforms.	History Pg.13,14,15	3x1=3

	5) To ensure sufficient employment, industrialisation would create more jobs. 6) Any other relevant point. (Any three points to be explained)	History Pg.33	3x1=3
17	**'Salt March' became an effective tool of resistance against colonialism because:** Mahatma Gandhi found in salt a powerful symbol that could unite the nation. Gandhiji sent a letter to Viceroy Irwin stating eleven demands. The most stirring of all was the demand to abolish the salt tax. Salt was the most essential item of food and was consumed by rich and poor alike. Irwin was unwilling to negotiate, so Gandhiji started Salt march with 78 volunteers. (On 6th April) he reached Dandi, violated law and made salt. This march developed the feeling of nationalism, people in different parts of the country broke the salt law and manufactured salt and demonstrated in front of government salt factories. (To be assessed as a whole)	History Pg63,64	3x1=3
18	**'Chotanagpur Plateau Region' has maximum concentration of Iron and Steel industries because:** 1) Low cost of iron ore is available 2) High grade raw material is in proximity 3) Cheap labour 4) Vast growth potential in the home market 5) Any other relevant point (Any three reasons to be explained)	Geog Pg:73	3x1=3
19 *	**Solar energy solves the energy problem in India to some extent because:** 1) India is a tropical country; it has enormous possibilities of tapping solar energy.		

	2) Solar energy is an important alternate source. 3) Government should educate the people for maximum use of solar Energy. 4) Government should give incentives and promote solar energy production in India. 5) The use of solar energy will be able to minimize the dependence of rural households on firewood and dung cakes. 6) It will contribute to environmental conservation. 7) Use of Solar Energy will reduce the pressure on conventional sources of energy. 8) Any other relevant point. (Any three points to be explained) ***Since it is value based question, children's view reflecting local conditions and additional points may be given due consideration.**	Geog Pg:62	3x1=3
20	**Democracy is accountable and responsive to the needs and expectations of the citizens because:** 1) In a democracy people have the right to choose their representatives and the people will have control over them. 2) Citizens have the right to participate in decision making that affects them all. This ensures that the working of the government is transparent. 3) Everybody expect the government to be attentive to the needs and expectations of the people. 4) It is expected that the democratic government develops mechanisms for citizens to hold the government accountable. 5) The opposition parties can also question and criticize the government policies. They keep a check on the ruling party and make sure that it does not misuse the power. 6) Any other relevant point (Any three points to be explained)	DP. Pg:91	3x1=3

21	**Globalisation and greater competition among producers has been advantages to consumers :** 1) Globalisation and greater competition among producers both local and foreign has been of advantage to consumers, particularly the well off sections of urban areas. 2) There is greater choice before these consumers who now enjoy improved quality and lower prices for several products. 3) People enjoy higher standards of living. 4) But the impact of globalization has not been uniform among producers and workers. 5) Services of the top Indian companies have been able to benefit from the increased competition. 6) They have invested in newer technology and production methods and raised their production standards. 7) Wide ranging choice of goods in our markets is a recent phenomenon and have brought changes in lives of people. 8) Any other relevant point (Any five points to be explained)	Eco Pg:66,67	5x1=5
22	**Problems posed during the First World War in India were:** 1) Huge increase in defence expenditure. 2) Taxes and customs duties were increased and income tax was introduced. 3) The prices increased –doubling during the war leading to extreme hardships for the common people. 4) Villages were called upon to supply soldiers and the forced recruitment in rural areas caused widespread anger. 5) Crop failure in many parts of India resulted in acute shortage of food. 6) Famine and Epidemics like influenza perished large number of people. 7) Any other relevant point. (Any five points to be explained)	History Pg:54	5x1=5

23	**Cotton textile industry was concentrated in the cotton growing belt in the early years because:** 1) Availability of raw cotton-eg belt of Maharashtra and Gujarat. 2) Nearness to market. 3) Transport 4) Port facilities 5) Cheap labour 6) Moist climate 7) Any other relevant factor (Any 5 factors to be explained)	Geog Pg:68	5x1=5
24	**Banks play an important role in developing the economy of India** 1) Banks keep money of the people in its safe custody. 2) Banks give interest on the deposited money to the people. 3) Banks mediate between those who have surplus money and those who are in need of money. 4) Banks provide loan to large number of people at low interest rate. 5) Banks promote agricultural and industrial sector by providing loans. 6) They also provide funds to different organizations. 7) Any other relevant point. (Any five points to be explained)	**Eco Pg**:42	5x1=5
25	**Abundantly available fossil fuel in India is Coal** 1) Peat-has low carbon and high moisture content and low heating capacity. 2) Lignite- is a low grade brown coal which is soft with high moisture content. It is used for generating electricity. 3) Bituminous- is the most popular coal of commercial use. It has a special value for smelting iron in blast furnaces. 4) Anthracite- is the highest quality hard coal.	Geog Pg-58	1+4=5

26	**"The democracy has been evolved through struggles and movements all over the world"** 1) The movement in Nepal was to establish democracy while in Bolivia involved claims on an elected democratic government. 2) In both the cases the struggles involved mass mobilization. 3) Public demonstration of mass support clinched the dispute. 4) It is possible that some significant decisions may take place through consensus and may not involve any conflict. 5) Democratic conflict is resolved through mass mobilization. 6) Any other relevant point. (To be assessed as a whole)	DP Pg:60,61	5
27	**Political Party is:** Political party is a group of people who come together to contest elections and hold power in the government. (2) **Three components of a political parties are:** 1) The leaders 2) The active members 3) The followers (These components to be described) (3)	History Pg:72,73	2+3=5
28	**Steps taken by French Revolutionaries to create a sense of collective identity among the French people were:** 1) The idea of La- Patrie (the Fatherland) and Le-Citoyen (the citizen) emphasized the notion of a united community enjoying equal rights under a constitution. 2) New French flag the tricolour was chosen to replace the former royal standard. 3) The Estate General was elected by the body of active citizen and renamed the National Assembly.		

	4) New Hymns were composed, oaths taken and martyrs commemorated all in the name of the nation. 5) A centralized administrative system was put in place and it formulated uniform laws for all citizen within its territory. 6) Internal customs duties and dues were abolished and a uniform system of weight and measures were adopted. 7) Regional dialects were discouraged and French became the common language of the nation. 8) Any other relevant point. (Any five points to be described) Or **Steps taken by the French for the development of the 'Mekong Delta region' were:** 1) The French built canals to drain lands in the Mekong delta to increase cultivation 2) The vast system of irrigation works-canals and earthworks-built mainly with forced labour increased the rice production. 3) It allowed export of Rice to the international market. 4) The area under Rice cultivation went up from 2,74,000 hectares in 1873 to 2.2 million hectares in 1930. 5) Vietnam exported 2/3rd of its Rice production and became the third largest exporter of Rice in the world. (Any 5 points to be described)	History Pg:5 History Pg:32	5x1=5 5x1=5
29	See answer on attached map: For Blind Candidates 29.1) Nagpur 29.2) Champaran 29.3) Kheda		3x1=3

30	See answer on attached map: For blind candidates 30.1) Chhatisgarh 30.2) Porbander 30.3) Bangalore/Mysore		3x1=3
	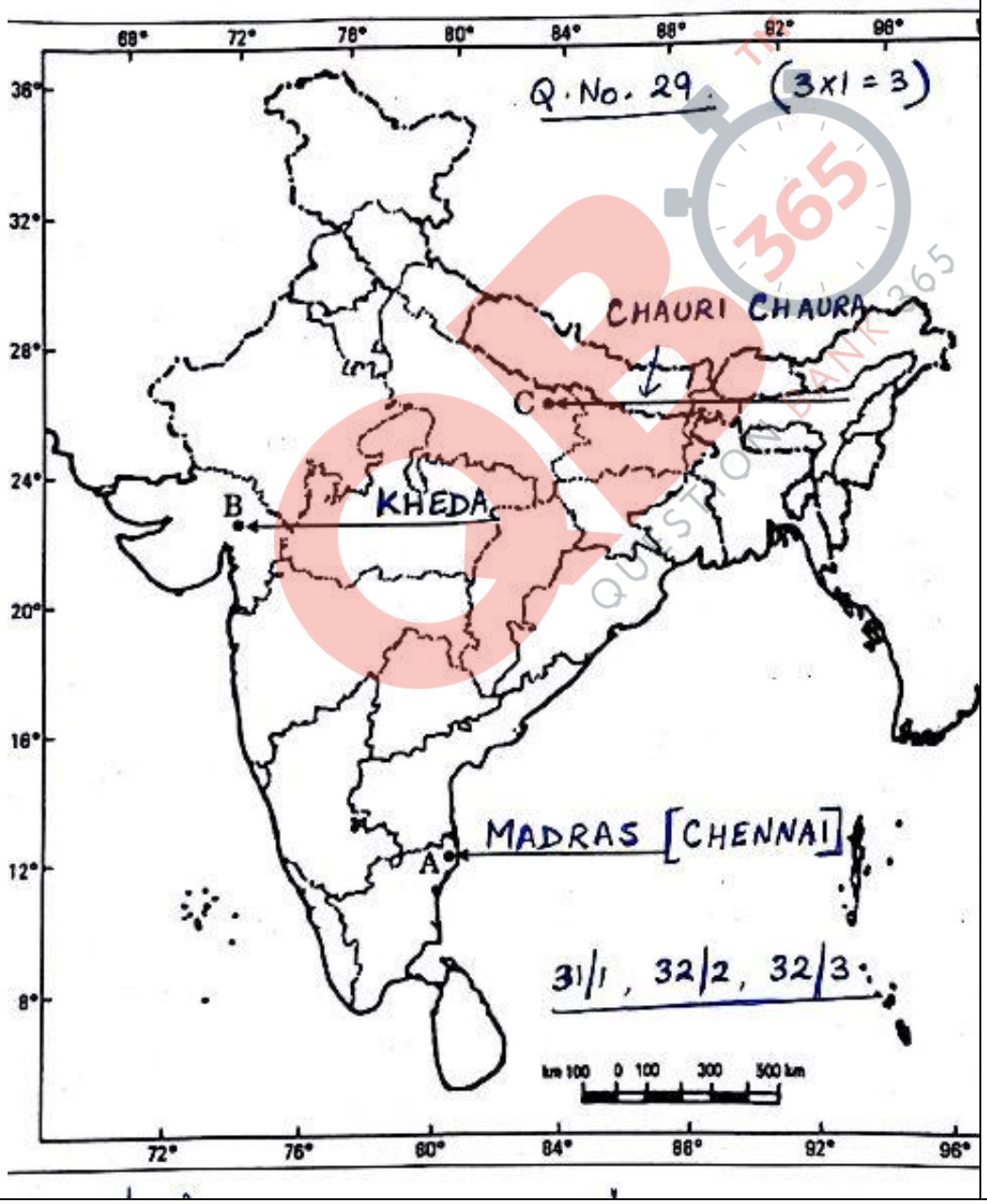		

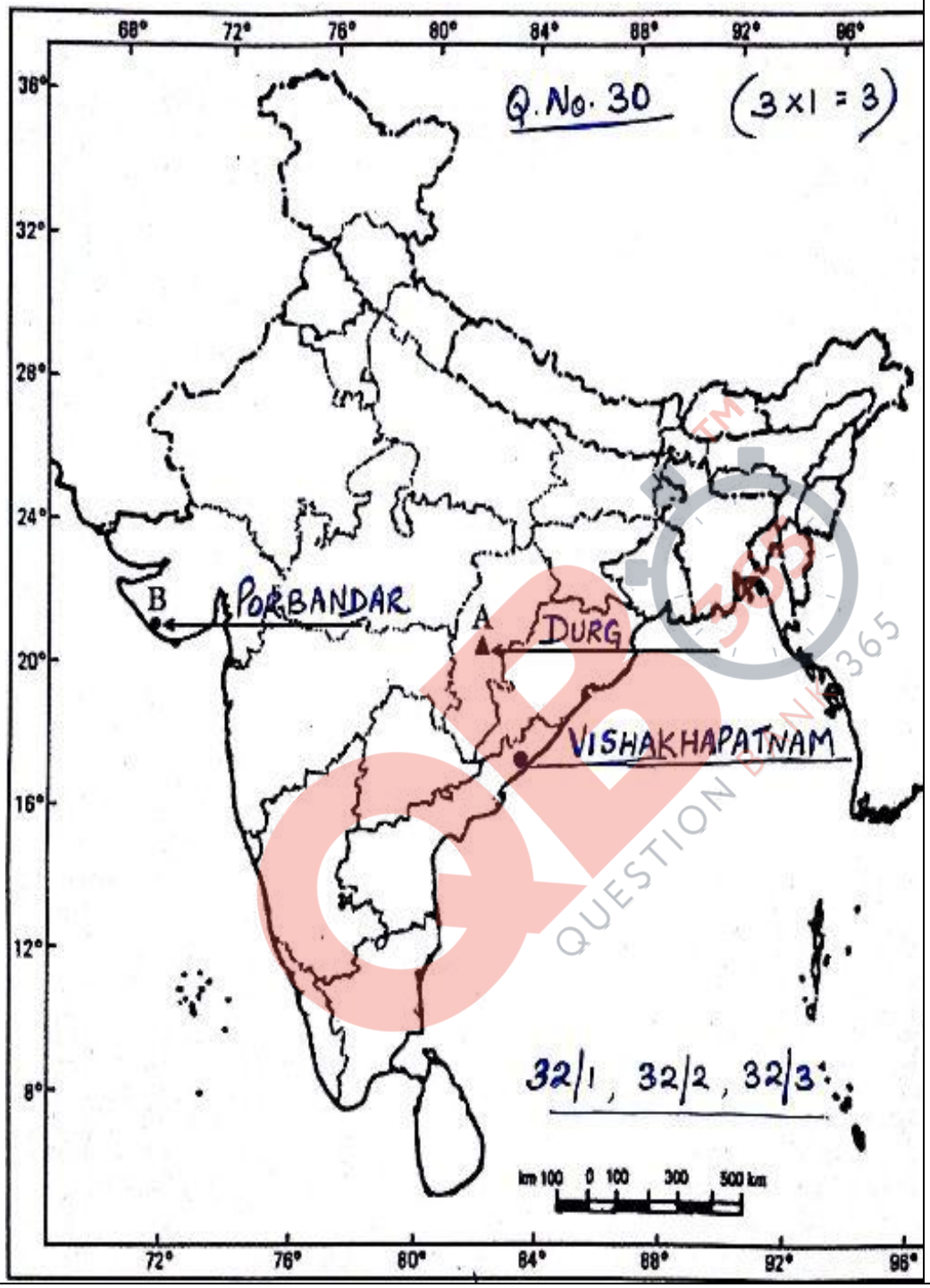
Q.No. 30
(3 x 1 = 3)
B
PORBANDAR
A
DURG
VISHAKHAPATNAM
32/1, 32/2, 32/3
km 100 0 100 300 500 km
68° 72° 76° 80° 84° 88° 92° 96°
36° 32° 28° 24° 20° 16° 12° 8°